ACTIVIDADES

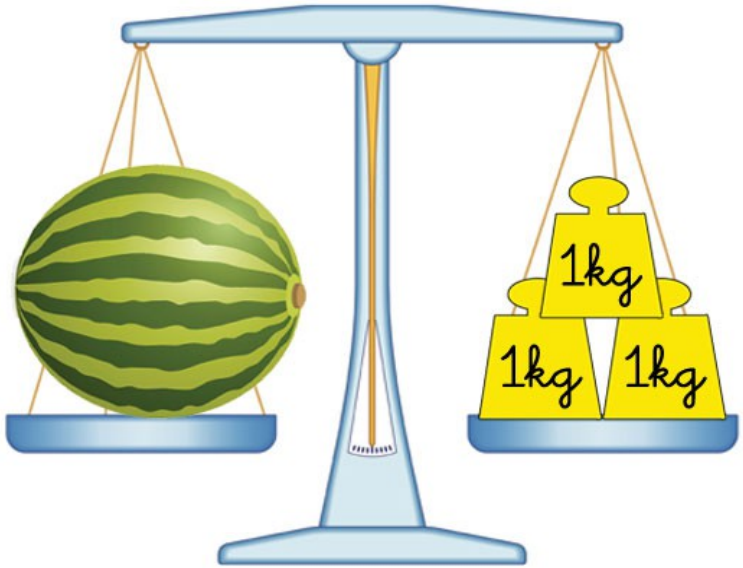

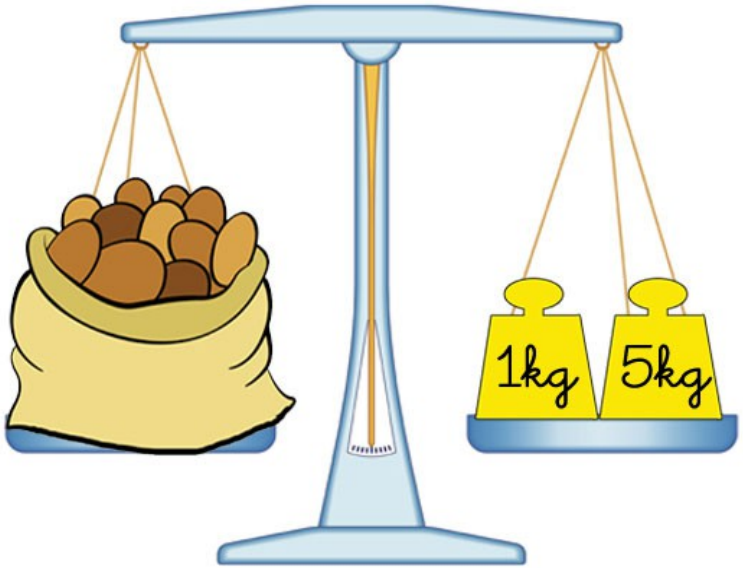

- Observa y completa

La sandía pesa _____ kg

Las patatas pesan _____ kg

- Dibuja las pesas necesarias

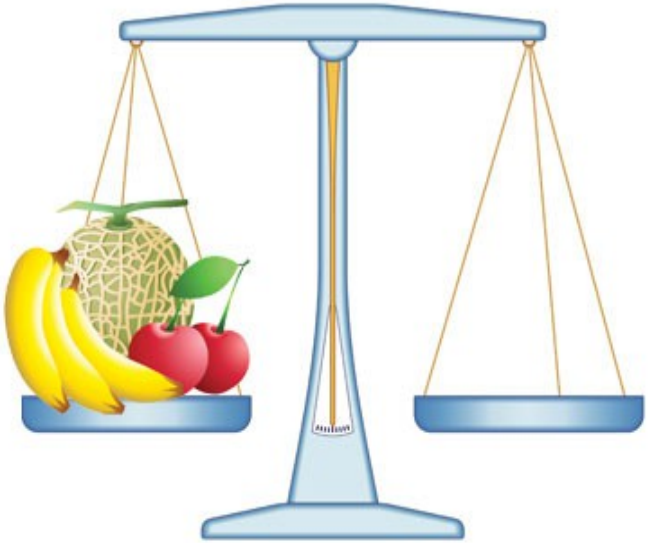

4 kg

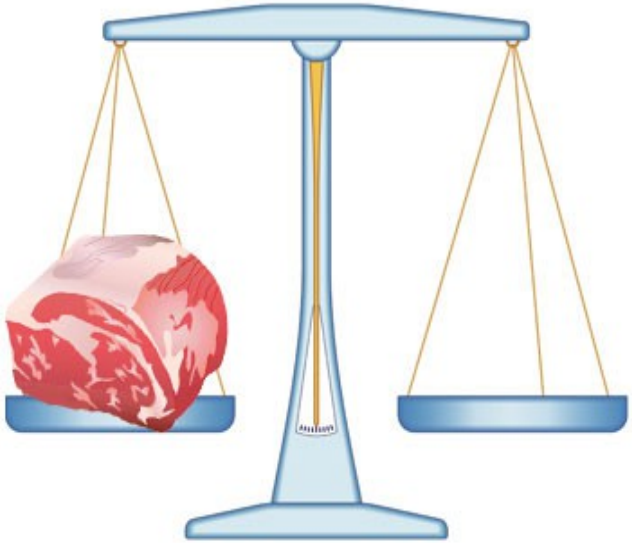

6 kg

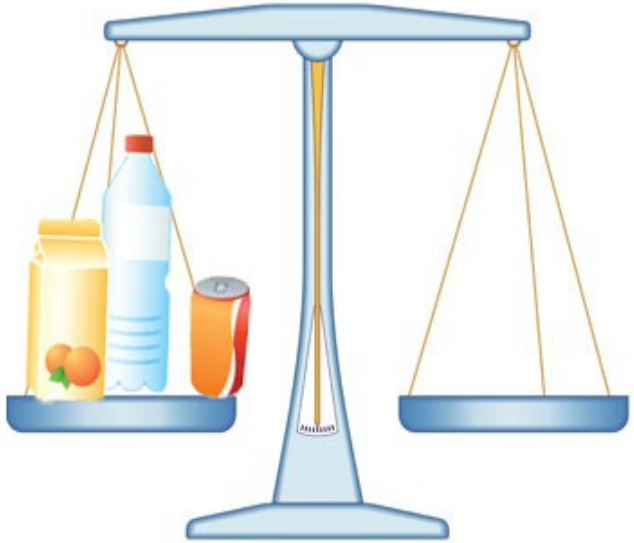

3 kg

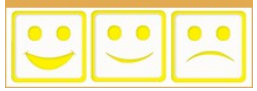

¿Cómo lo he hecho?

conmishijos